Name: _____

Fractions

Instructions: circle correct amount to represent the numeral.

$\frac{7}{10}$

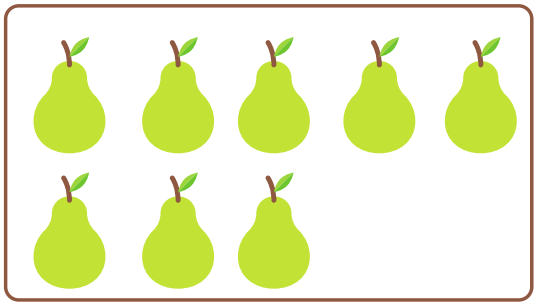

$\frac{4}{9}$

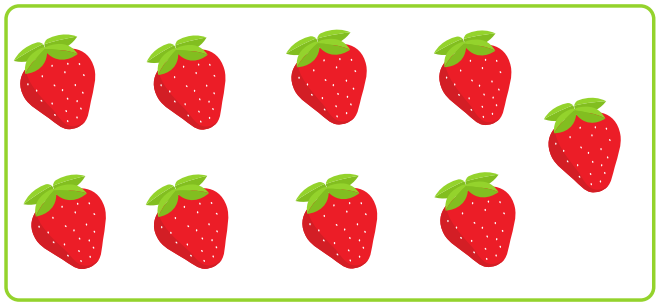

$\frac{2}{3}$

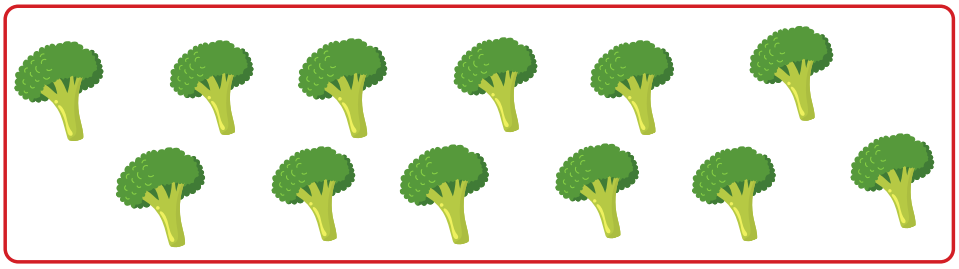

Hint: You can make equal groups of objects before finding fractions.

$\frac{3}{4}$

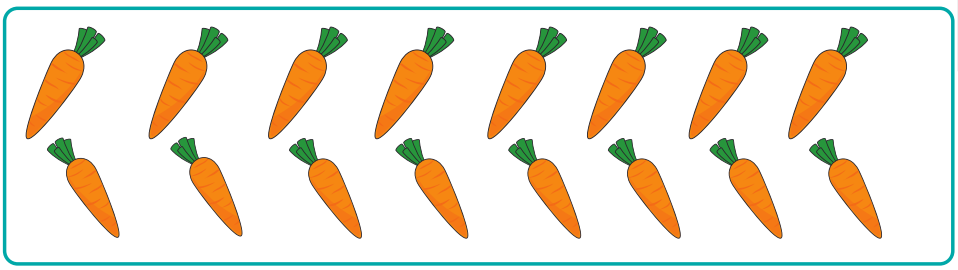

$\frac{3}{5}$

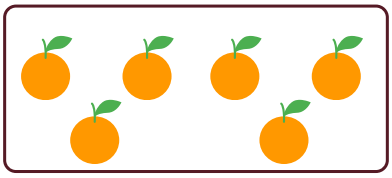

created by:freeprintableforkids.com