Name: _____

Fractions

Circle objects representing the fraction and show which fraction which is greater. (>, < or =)

$\frac{3}{5}$

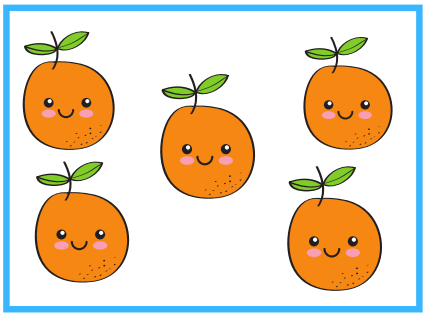

$\square$

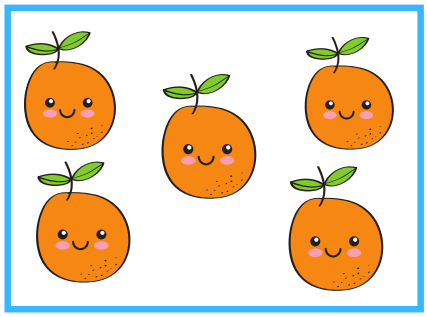

$\frac{2}{5}$

$\frac{4}{7}$

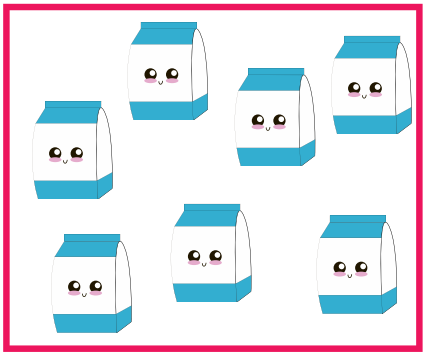

$\square$

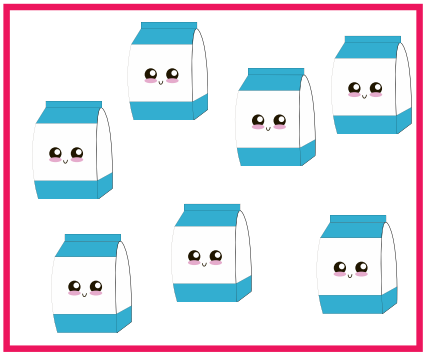

$\frac{6}{7}$

$\frac{7}{8}$

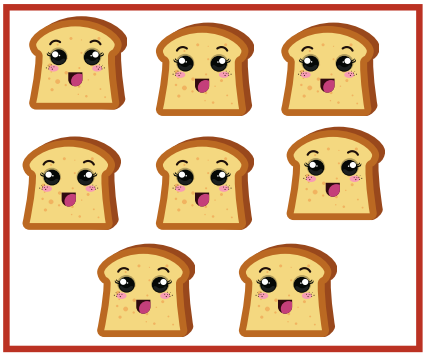

$\square$

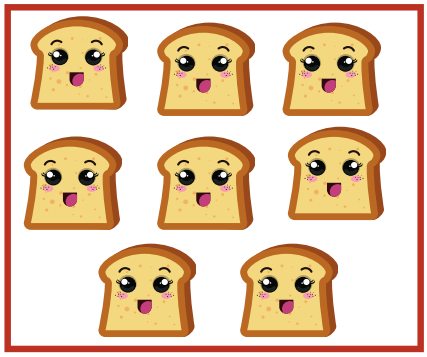

$\frac{3}{8}$

$\frac{9}{12}$

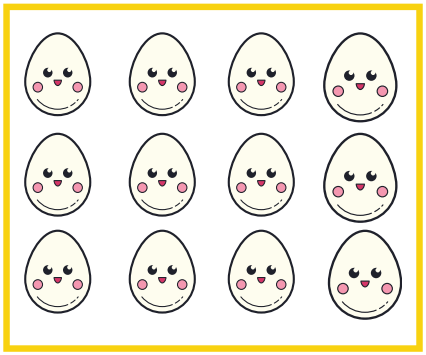

$\square$

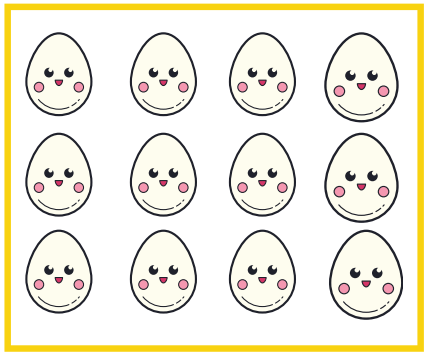

$\frac{6}{12}$

created by:freeprintableforkids.com