Name: _____

Fractions

color the correct fraction and find out which one is greater.

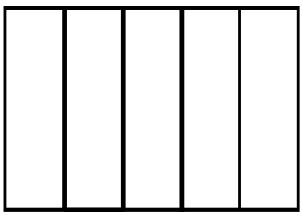

$\frac{3}{5}$

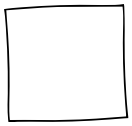

$\frac{3}{10}$

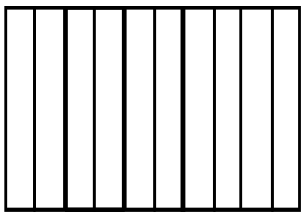

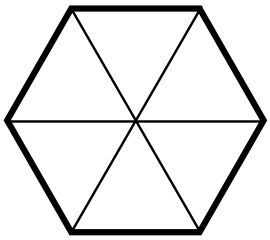

$\frac{2}{6}$

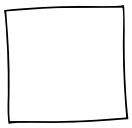

$\frac{2}{12}$

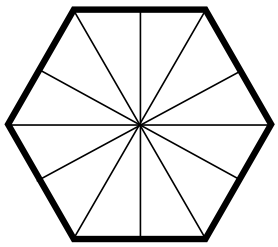

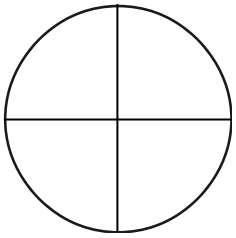

$\frac{2}{4}$

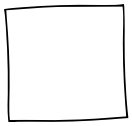

$\frac{4}{8}$

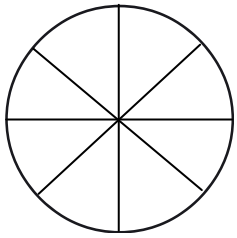

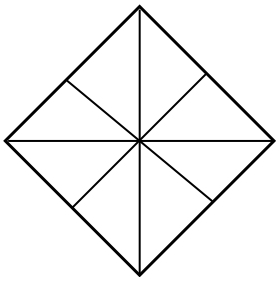

$\frac{6}{8}$

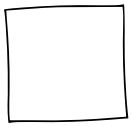

$\frac{2}{4}$

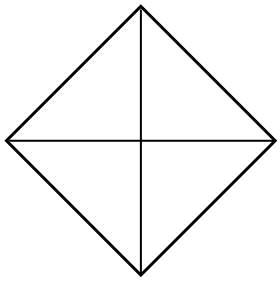

created by:freeprintableforkids.com