


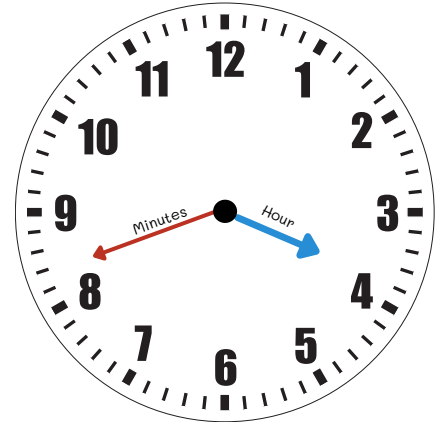
Name : _____

Write the correct time shown in clock below.



_____ Minutes past _____

_____ Minutes to _____




_____ Minutes past _____

_____ Minutes to _____



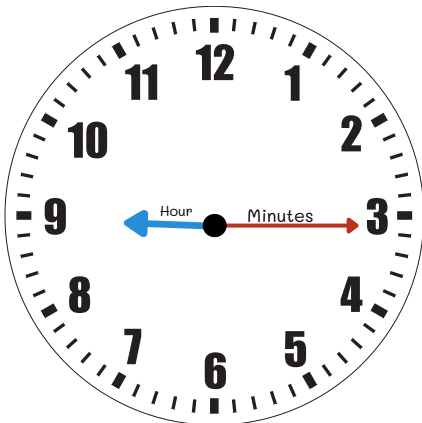
_____ Minutes past _____

_____ Minutes to _____




_____ Minutes past _____

_____ Minutes to _____



_____ Minutes past _____

_____ Minutes to _____



_____ Minutes past _____

_____ Minutes to _____